Homework 3

(Due date: March 22nd @ 7:30 pm)
Presentation and clarity are very important! Show your procedure!

PROBLEM 1

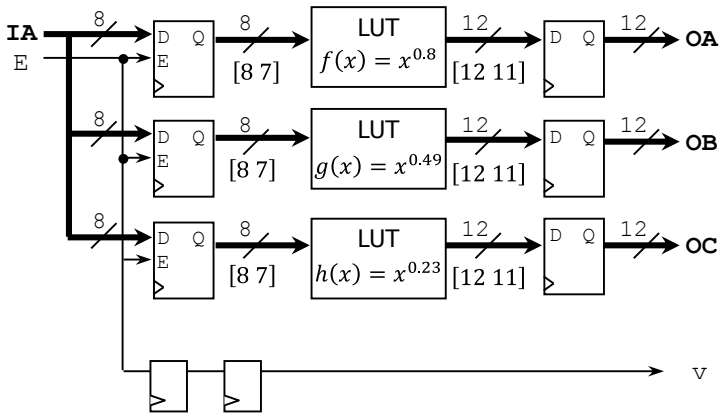

(75 PTS)

- Implement the following circuit using the LUT approach.
  - ✓ Input format: [8 7] (unsigned)
  - ✓ Output format: [12 11] (unsigned)

- Pre-compute the LUT values and store them as binary numbers in a text file. Your VHDL code should read the text file.

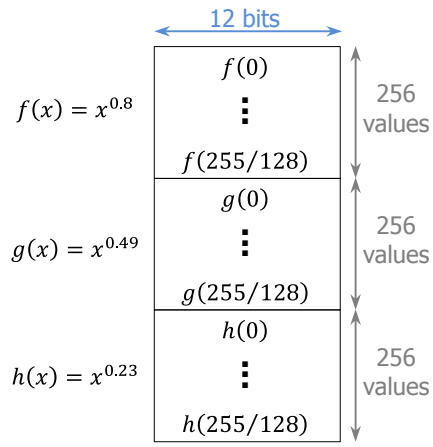

- The text file should be divided as follows: the first 256 entries for the first function, the second 256 entries for the second function, and the third 256 entries for the third function:

SIMULATION

- Create a testbench to test your circuit. The testbench must generate all the possible input cases (from 00000000 to 11111111) and write the output results in a text file. For simplicity's sake, it is suggested that you write three 12-bit words per line (256 lines), where each 12-bit word represents the output of a different function.
- To verify the correct operation of your circuit, compare the text file you are generating on the Simulation with the input text file you created for Synthesis.
- Upload the following files to Moodle (an assignment will be created):
  - ✓ VHDL code
  - ✓ VHDL testbench
  - ✓ Input and output text files.

PROBLEM 2

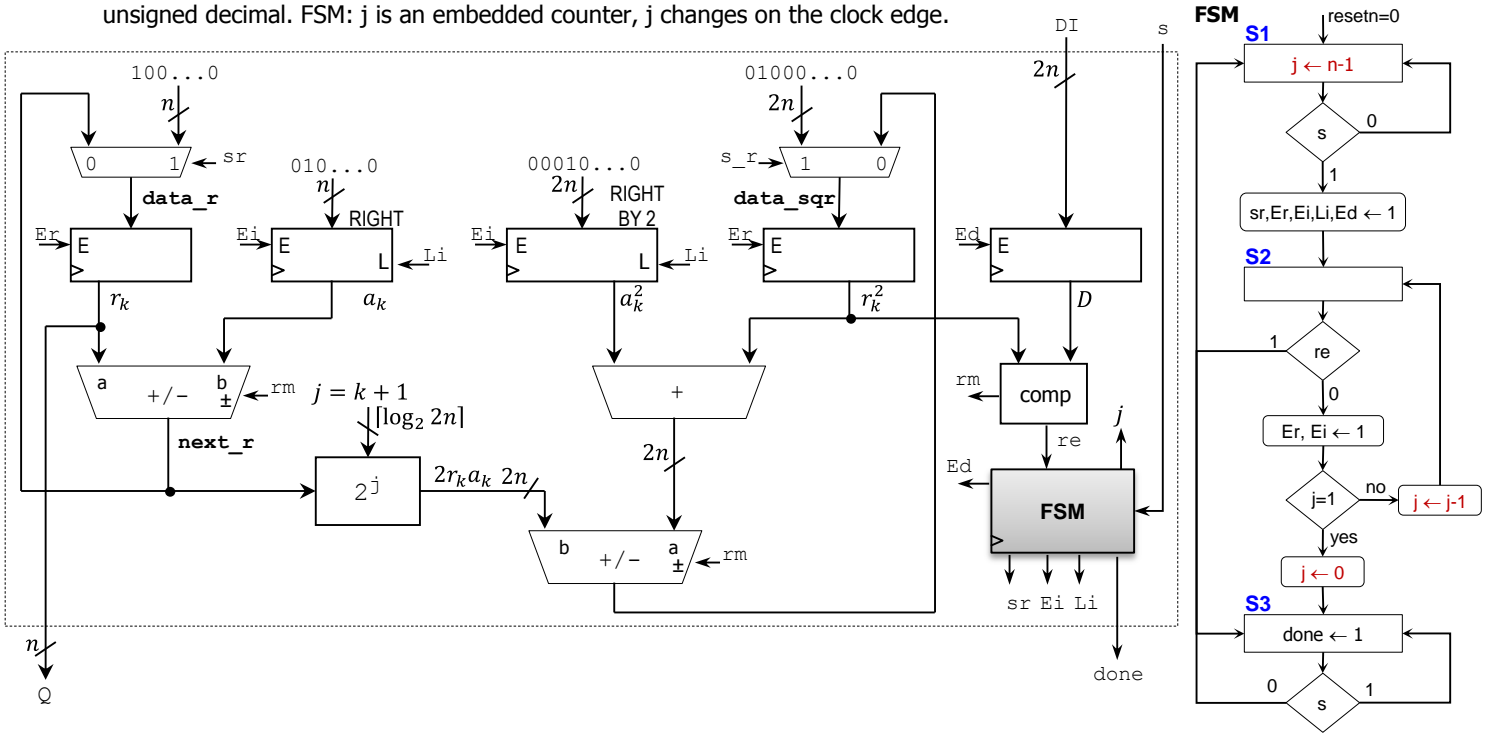

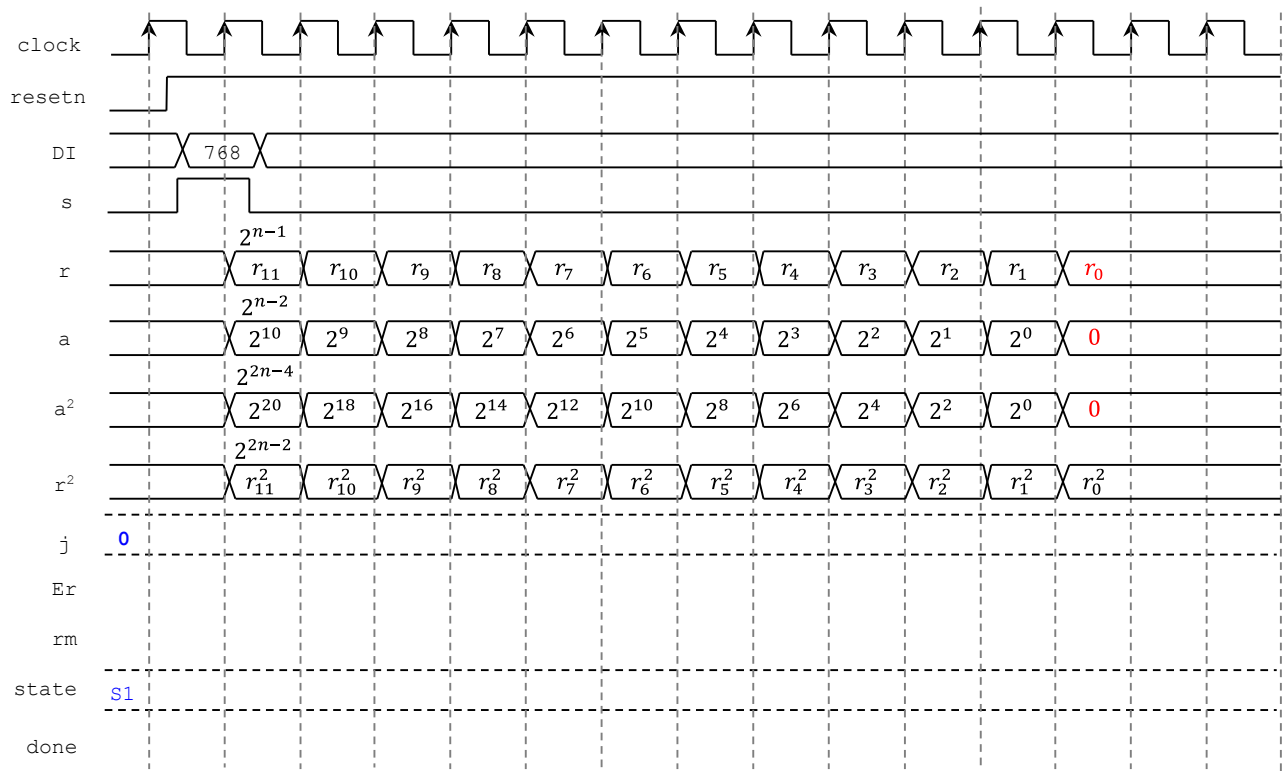

(15 PTS)

- Complete the timing diagram of the following circuit, which computes integer square root using a binary search approach. $n = 12$. Note that $rm = 1\ if\ r_k^2 > D, else\ 0$, $re = 1\ if\ r_k^2 = D, else\ 0$. Shift registers: serial input is '0'. The value of D is an unsigned decimal. FSM: j is an embedded counter, j changes on the clock edge.

r_{11}	r_{10}	r_9	r_8	r_7	r_6	r_5	r_4	r_3	r_2	r_1	r_0

PROBLEM 3 (10 PTS)

- Attach a printout of your Initial Project Report (no more than a page). This report should contain the project title, a brief project description, and the current status of the project. Use the provided template (`Final Project - Report Template.docx`).